Solutions Quiz 1

(January 26th @ 5:30 pm)

Problem 1

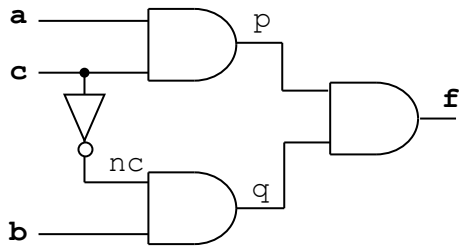

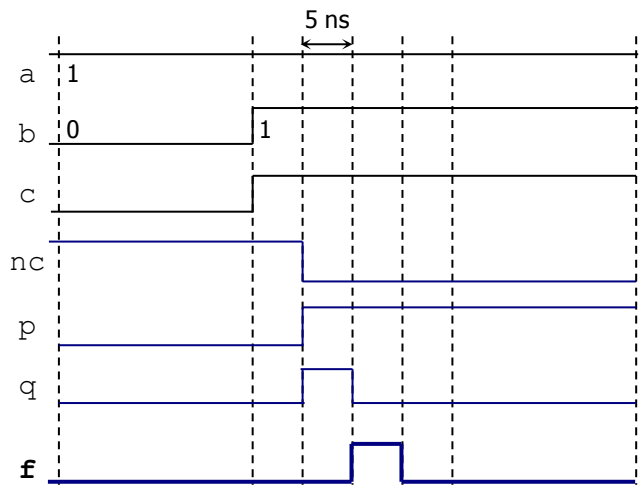

(30 pts)

- Complete the timing diagram of the digital circuit shown below. You must consider the propagation delays. Assume the propagation delay of every gate is 5 ns. The initial values of all signals are plotted in the figure.

Problem 2

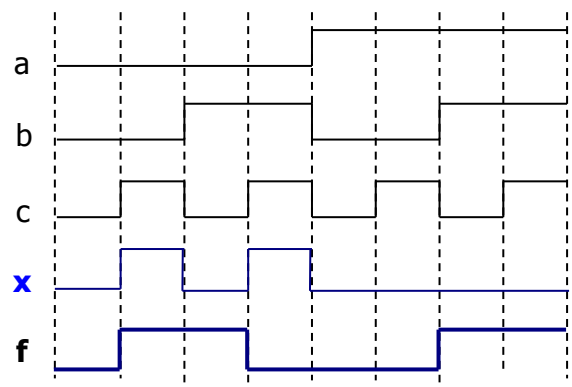

(30 pts)

- Complete the timing diagram of the logic circuit whose VHDL description is shown below:

```
library ieee;
use ieee.std_logic_1164.all;

entity test is
  port ( a, b, c: in std_logic;
         f: out std_logic);
end test;

architecture struct of test is
  signal x: std_logic;
begin
  f <= x xor b;
  x <= not(a) and c;
end struct;
```

Problem 3 (40 pts)

- The following is the timing diagram of a logic circuit with three inputs. Simplify the Boolean expression of the circuit and sketch the minimized circuit.

c \ ab	00	01	11	10
0	0	1	0	0
1	1	0	1	1

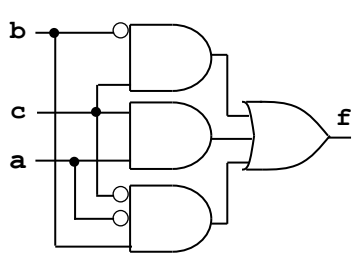

$f = ac + \bar{b}c + \bar{a}b\bar{c}$

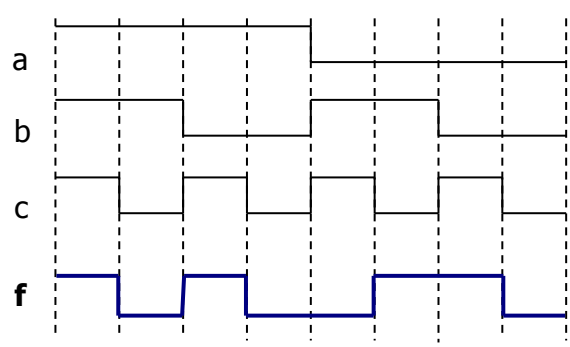